Telling Time Worksheet #5-5

Solutions

1)

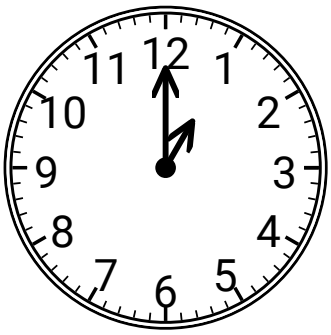

1 : 00

2)

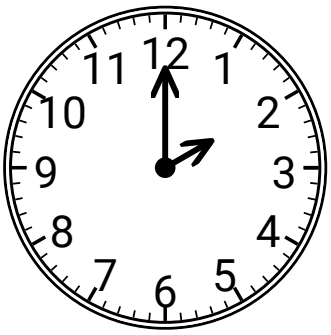

2 : 00

3)

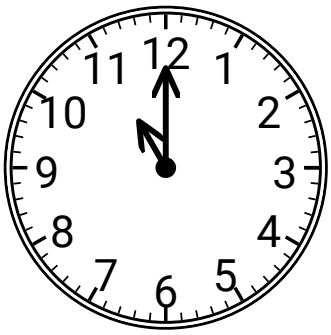

11 : 00

4)

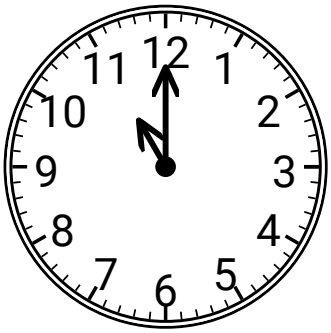

11 : 00

5)

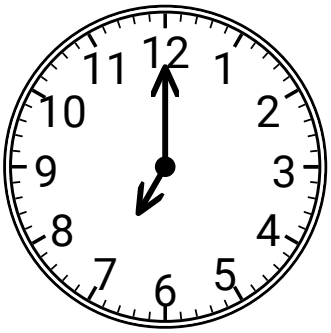

7 : 00

6)

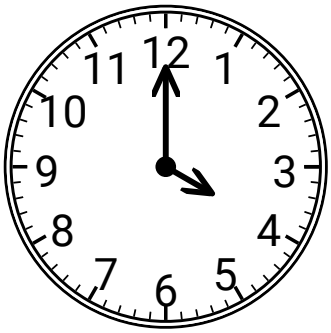

4 : 00

7)

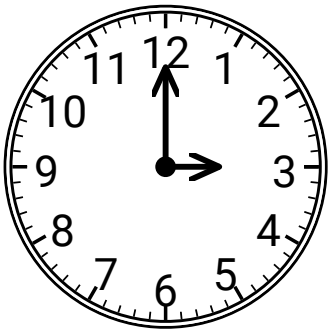

3 : 00

8)

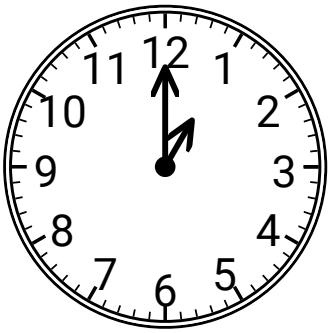

1 : 00

9)

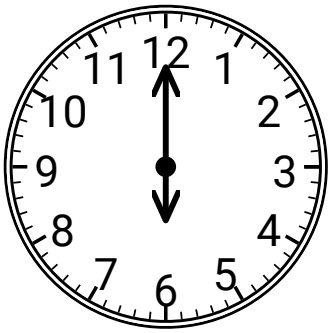

6 : 00

TEMPLATETROVE.COM