Telling Time Worksheet #5-4

Solutions

1)

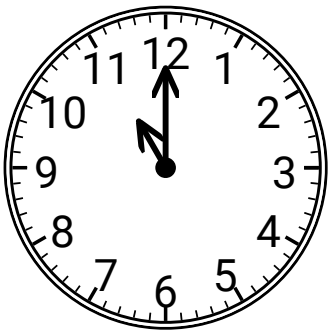

11 : 00

2)

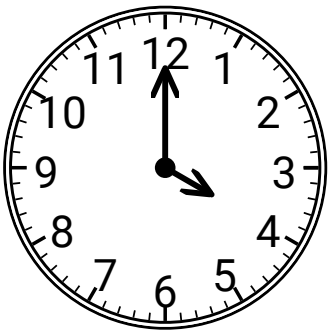

4 : 00

3)

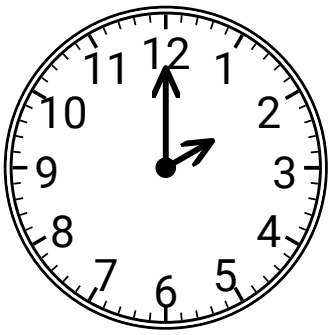

2 : 00

4)

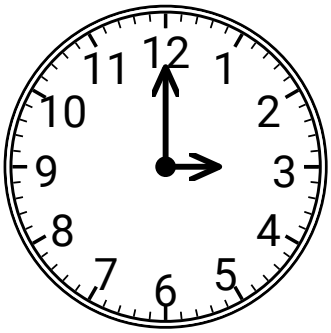

3 : 00

5)

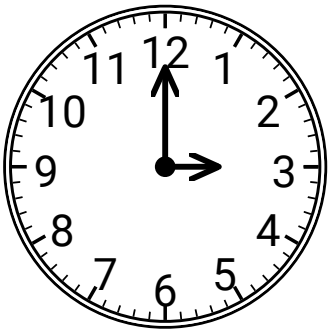

3 : 00

6)

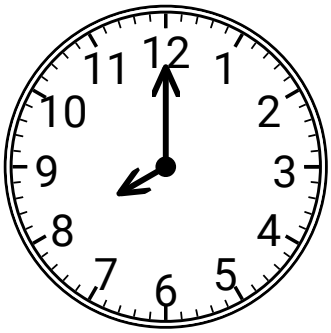

8 : 00

7)

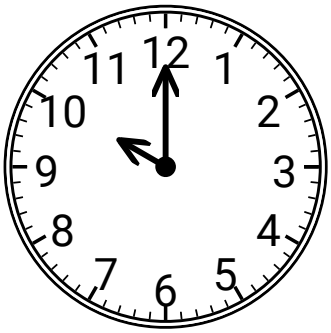

10 : 00

8)

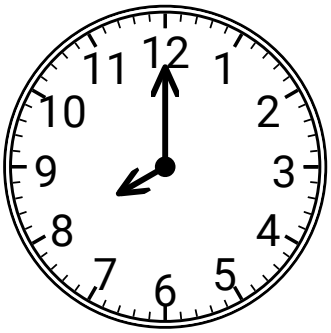

8 : 00

9)

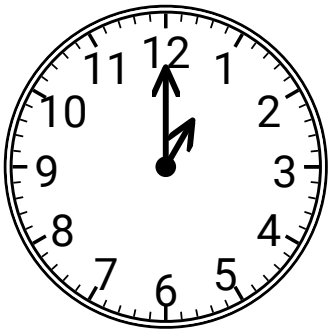

1 : 00

TEMPLATETROVE.COM