Telling Time Worksheet #4-4

Solutions

1)

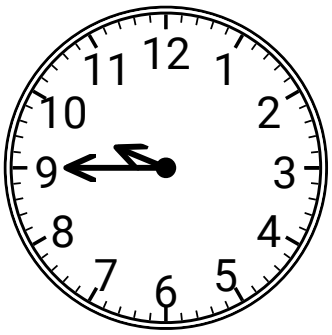

Quarter to 10:00

2)

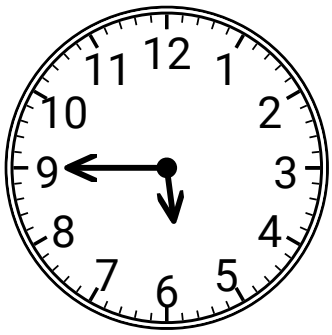

Quarter to 6:00

3)

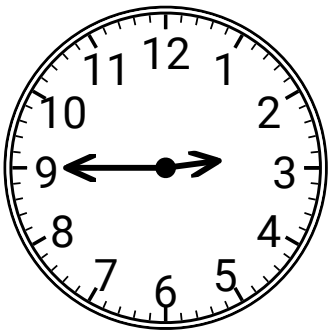

Quarter to 3:00

4)

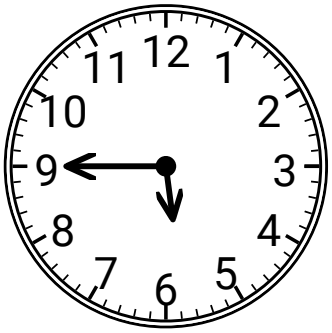

Quarter to 6:00

5)

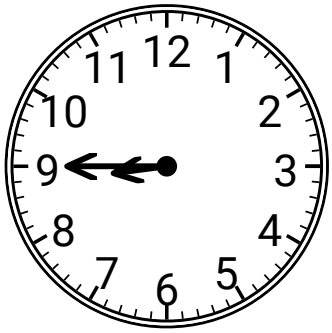

Quarter to 9:00

6)

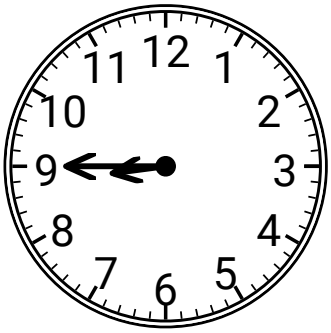

Quarter to 9:00

7)

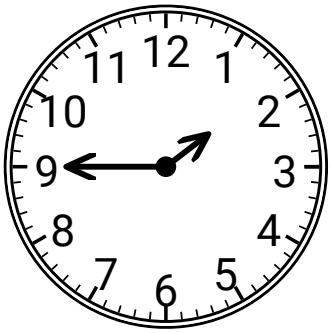

Quarter to 2:00

8)

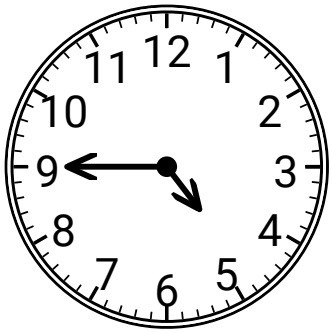

Quarter to 5:00

9)

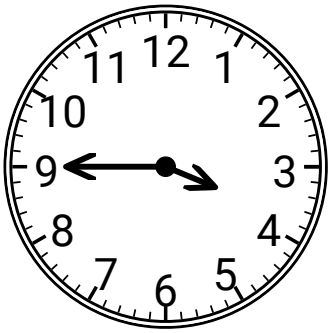

Quarter to 4:00

TEMPLATETROVE.COM