Telling Time Worksheet #4-2

Write the time shown below each clock.

1) 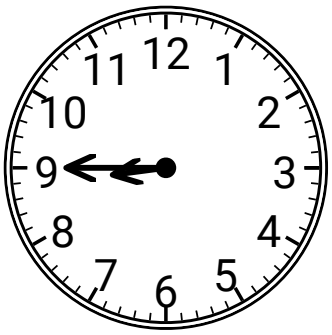

Quarter to _____

2) 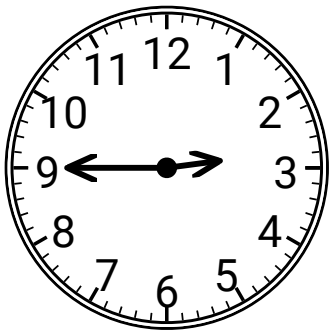

Quarter to _____

3) 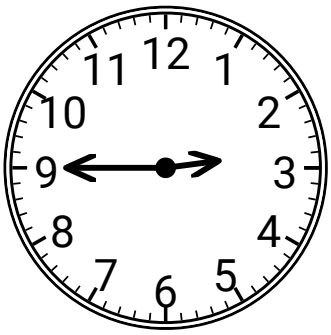

Quarter to _____

4) 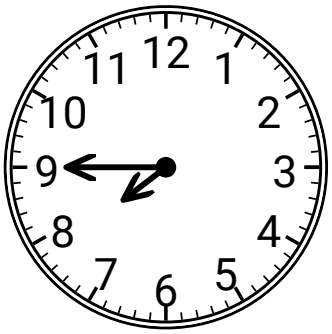

Quarter to _____

5) 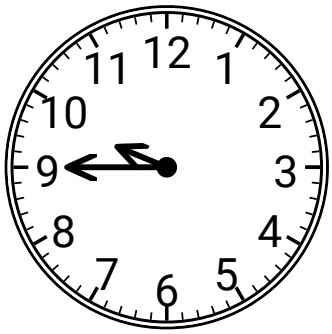

Quarter to _____

6) 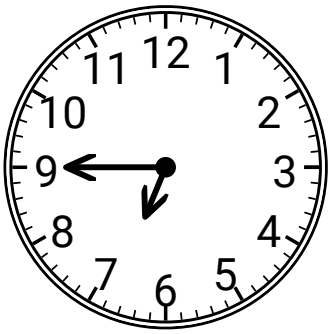

Quarter to _____

7) 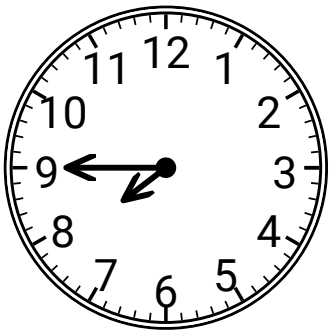

Quarter to _____

8) 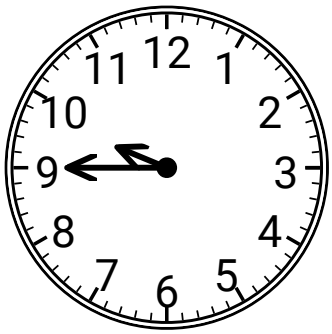

Quarter to _____

9) 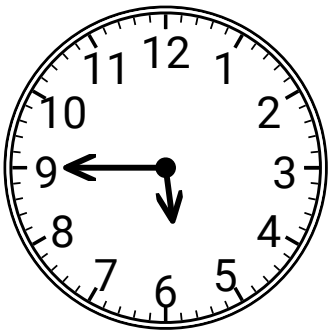

Quarter to _____

TEMPLATETROVE.COM