Telling Time Worksheet #3

Write the time shown below each clock.

1)

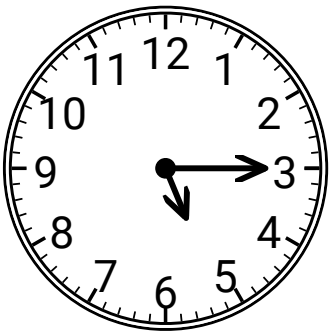

Quarter past ____

2)

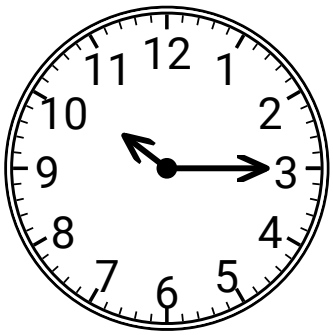

Quarter past ____

3)

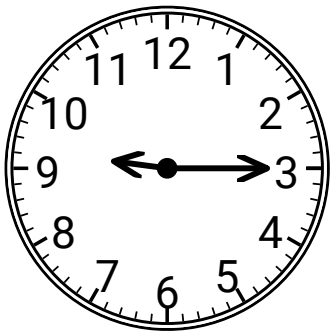

Quarter past ____

4)

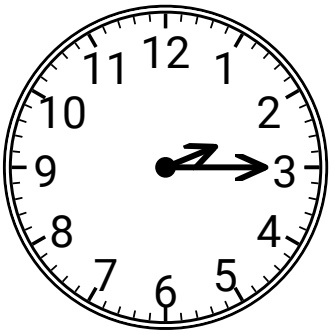

Quarter past ____

5)

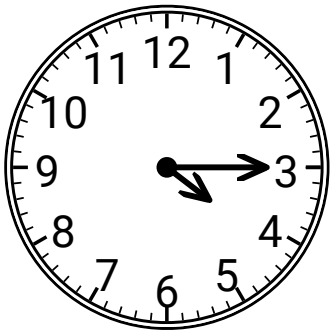

Quarter past ____

6)

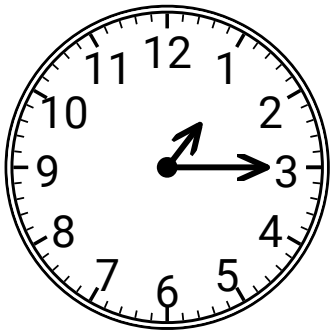

Quarter past ____

7)

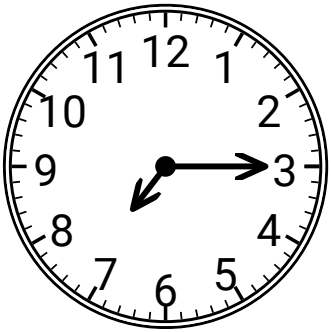

Quarter past ____

8)

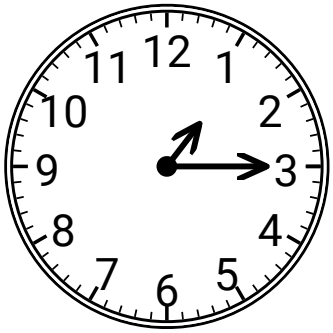

Quarter past ____

9)

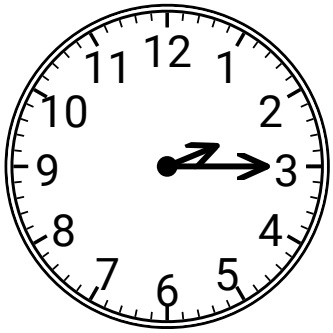

Quarter past ____

TEMPLATETROVE.COM