Telling Time Worksheet #3

Solutions

1)

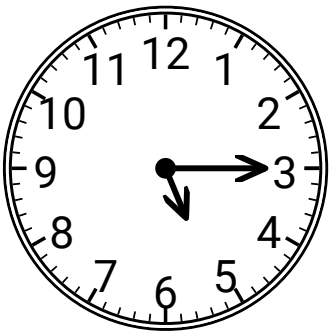

Quarter past 5:00

2)

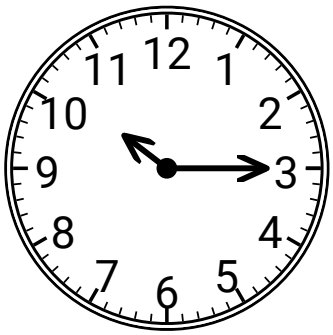

Quarter past10:00

3)

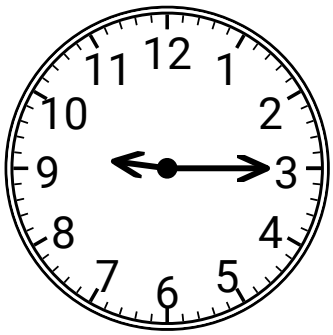

Quarter past 9:00

4)

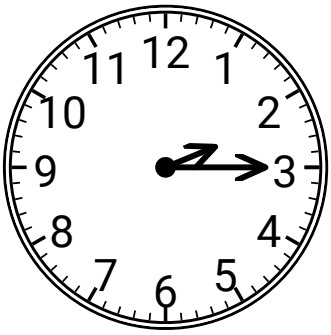

Quarter past 2:00

5)

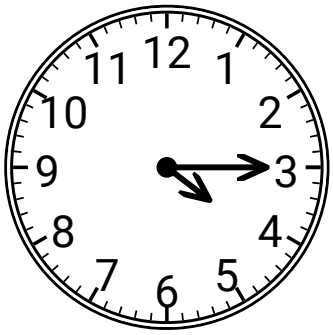

Quarter past 4:00

6)

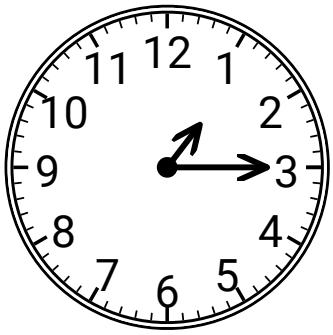

Quarter past 1:00

7)

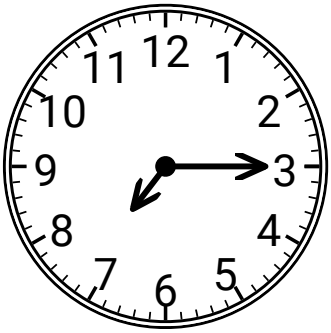

Quarter past 7:00

8)

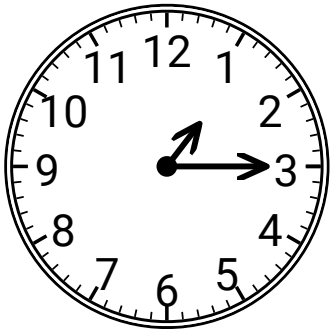

Quarter past 1:00

9)

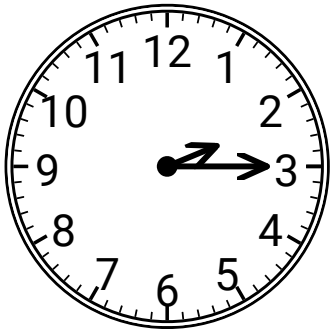

Quarter past 2:00

TEMPLATETROVE.COM