Telling Time Worksheet #3-5

Solutions

1)

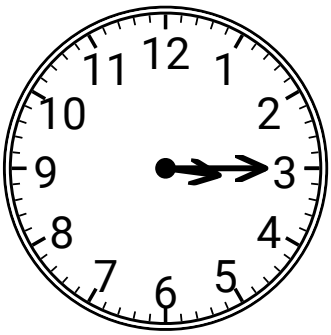

Quarter past 3:00

2)

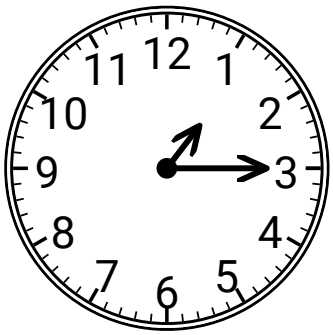

Quarter past 1:00

3)

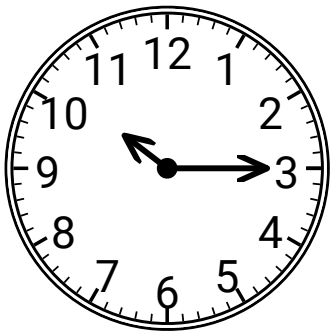

Quarter past 10:00

4)

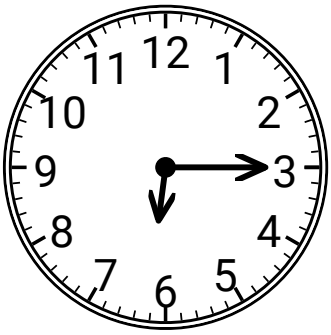

Quarter past 6:00

5)

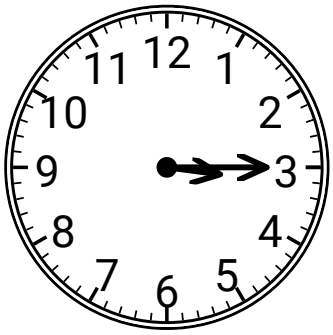

Quarter past 3:00

6)

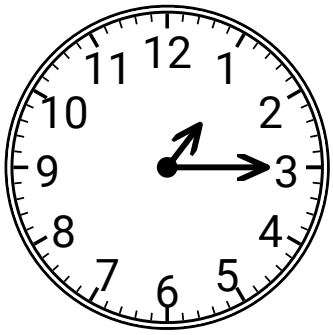

Quarter past 1:00

7)

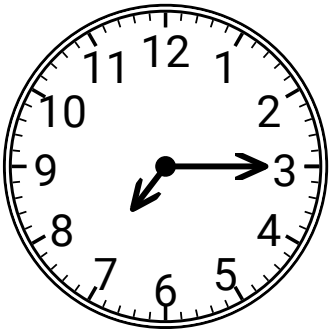

Quarter past 7:00

8)

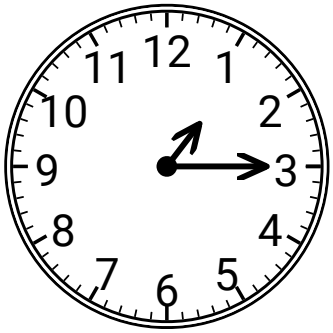

Quarter past 1:00

9)

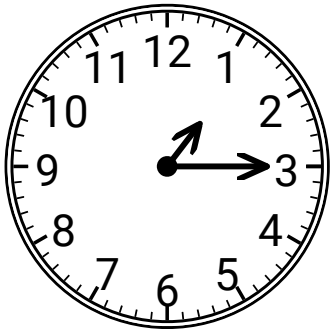

Quarter past 1:00

TEMPLATETROVE.COM