Telling Time Worksheet #3-4

Write the time shown below each clock.

1)

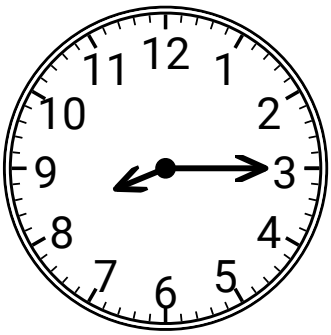

Quarter past _____

2)

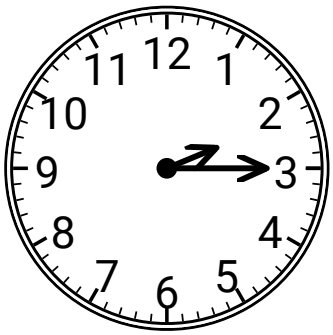

Quarter past _____

3)

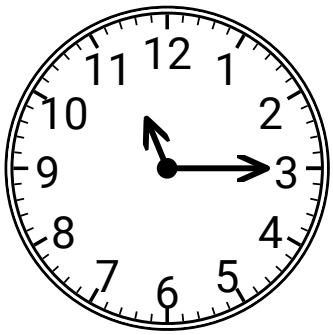

Quarter past _____

4)

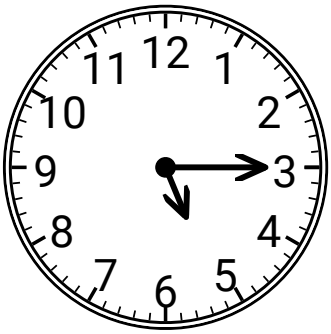

Quarter past _____

5)

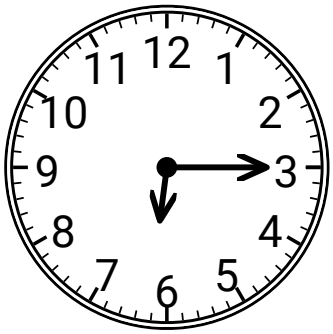

Quarter past _____

6)

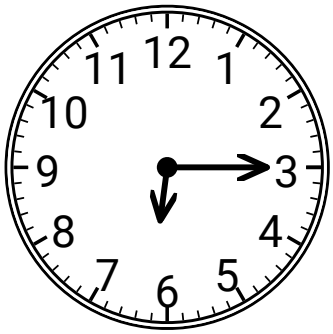

Quarter past _____

7)

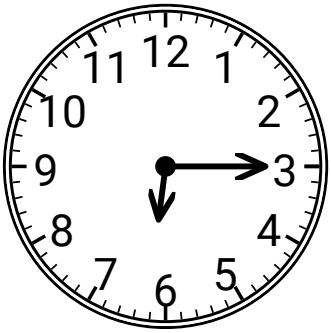

Quarter past _____

8)

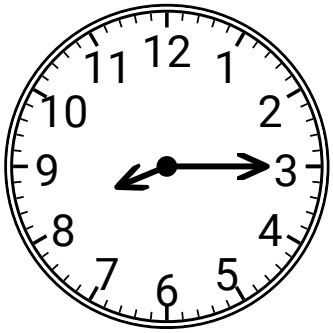

Quarter past _____

9)

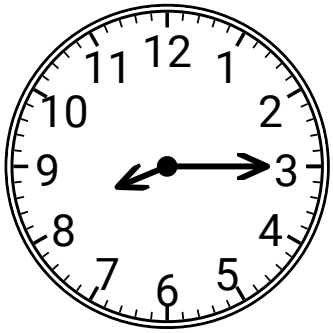

Quarter past _____

TEMPLATETROVE.COM