Telling Time Worksheet #3-2

Solutions

1)

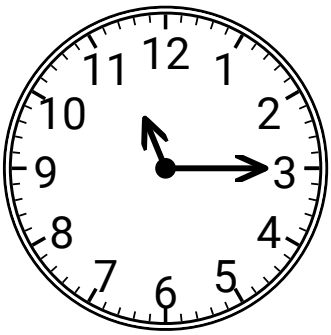

Quarter past 11:00

2)

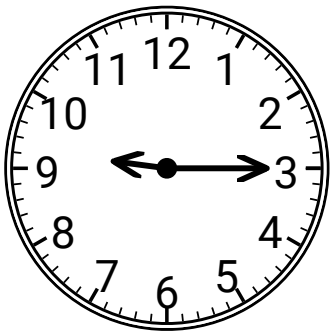

Quarter past 9:00

3)

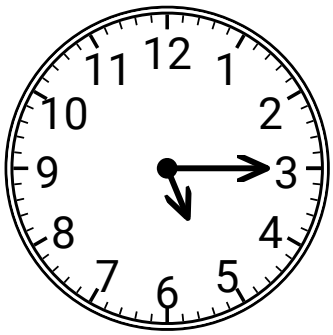

Quarter past 5:00

4)

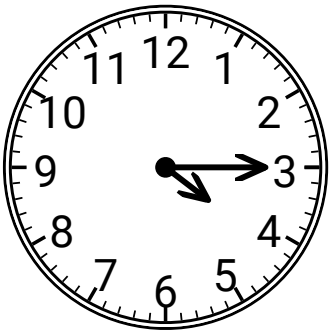

Quarter past 4:00

5)

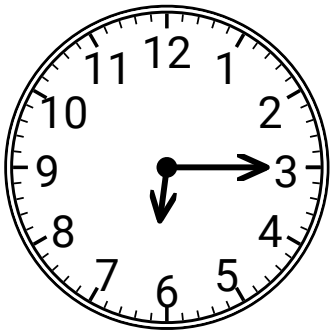

Quarter past 6:00

6)

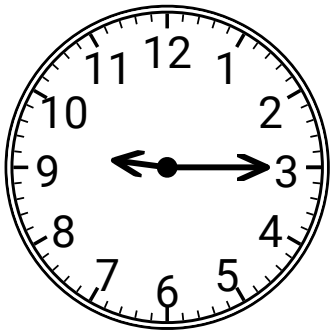

Quarter past 9:00

7)

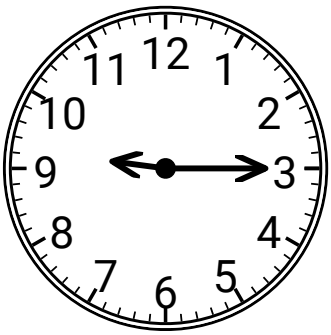

Quarter past 9:00

8)

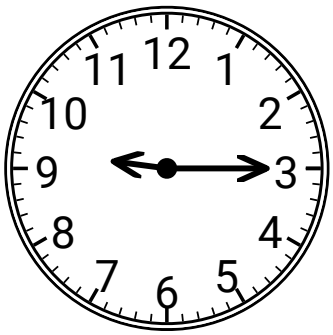

Quarter past 9:00

9)

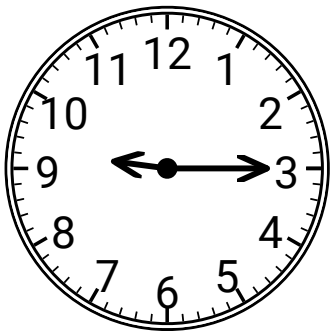

Quarter past 9:00

TEMPLATETROVE.COM