Telling Time Worksheet #2

Solutions

1)

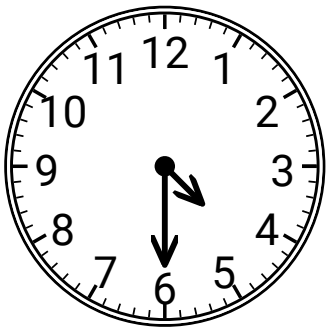

Half past 4:00

2)

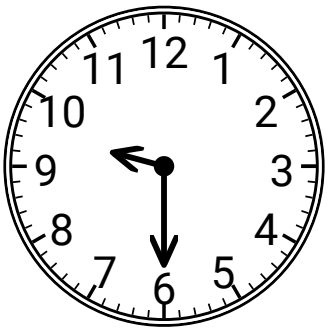

Half past 9:00

3)

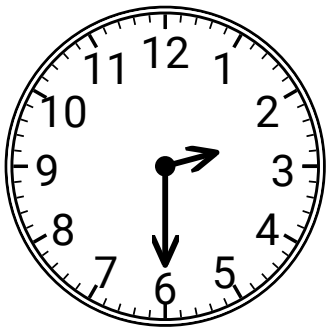

Half past 2:00

4)

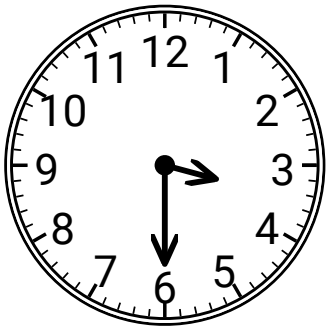

Half past 3:00

5)

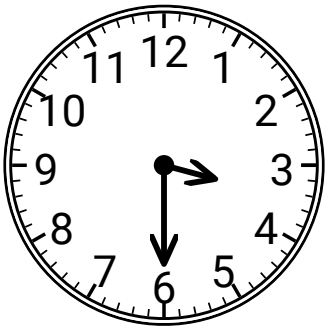

Half past 3:00

6)

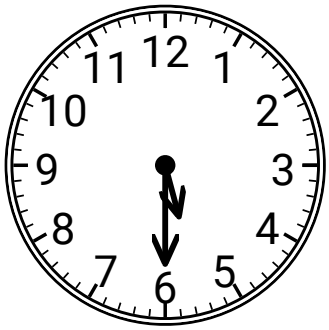

Half past 5:00

7)

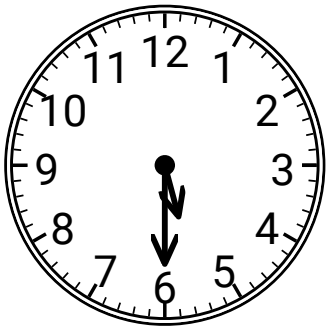

Half past 5:00

8)

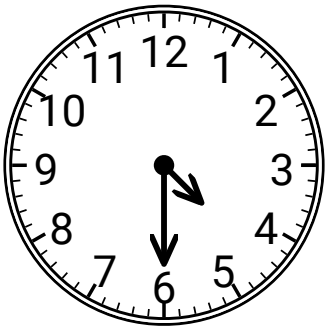

Half past 4:00

9)

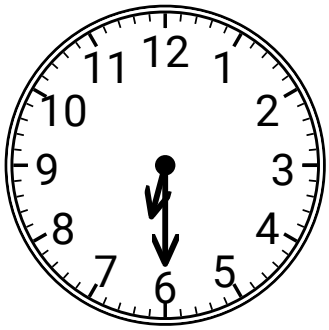

Half past 6:00

TEMPLATETROVE.COM