Telling Time Worksheet #2-5

Solutions

1)

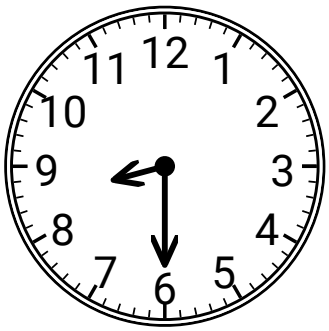

Half past 8:00

2)

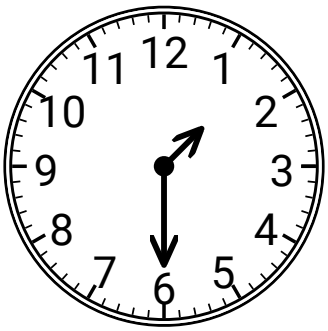

Half past 1:00

3)

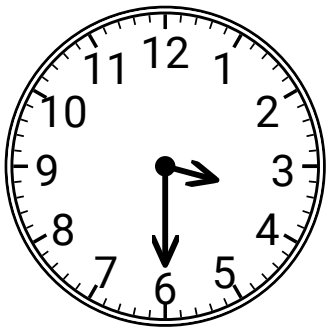

Half past 3:00

4)

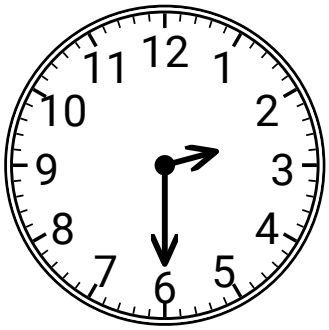

Half past 2:00

5)

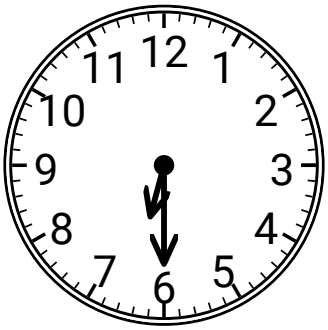

Half past 6:00

6)

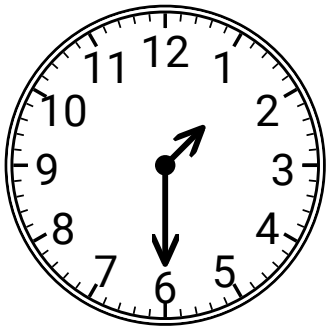

Half past 1:00

7)

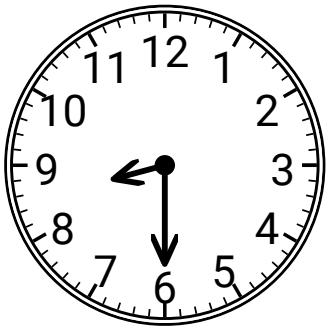

Half past 8:00

8)

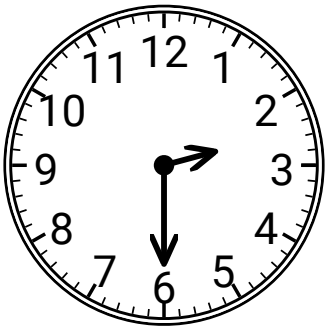

Half past 2:00

9)

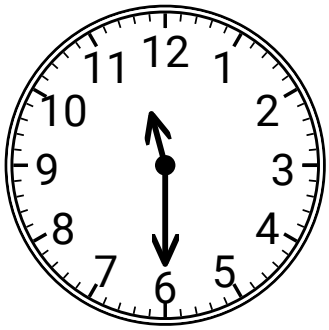

Half past 11:00

TEMPLATETROVE.COM