Telling Time Worksheet #2-4

Solutions

1)

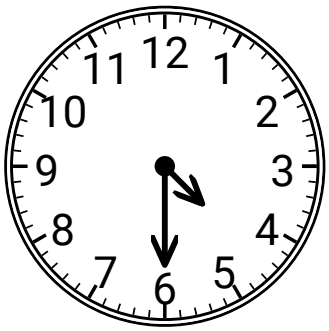

Half past 4:00

2)

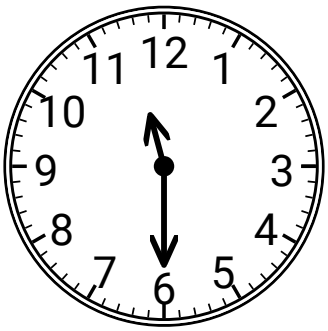

Half past 11:00

3)

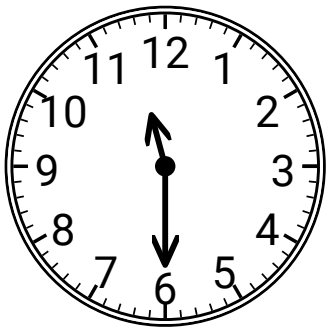

Half past 11:00

4)

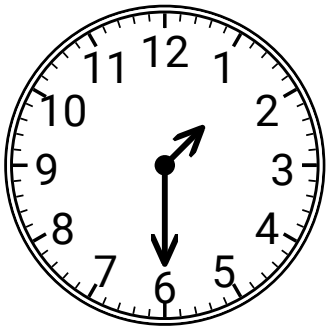

Half past 1:00

5)

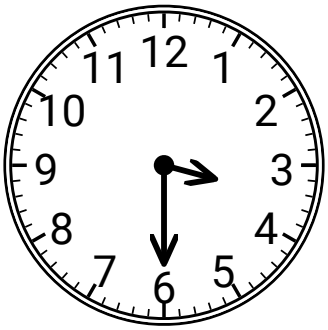

Half past 3:00

6)

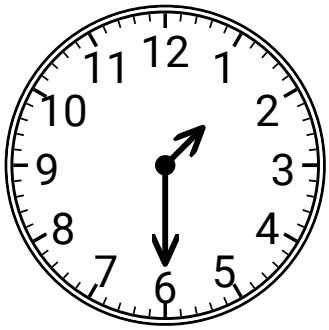

Half past 1:00

7)

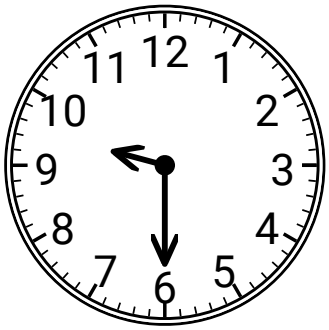

Half past 9:00

8)

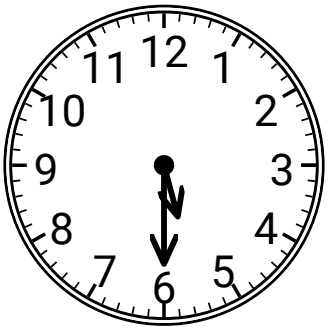

Half past 5:00

9)

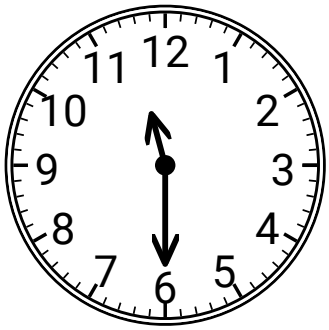

Half past 11:00

TEMPLATETROVE.COM