Telling Time Worksheet #2-3

Solutions

1) 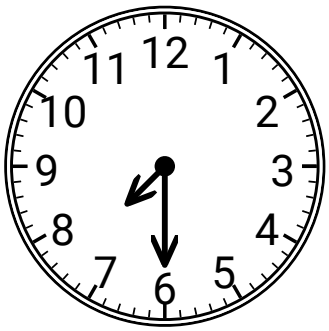

Half past 7:00

2) 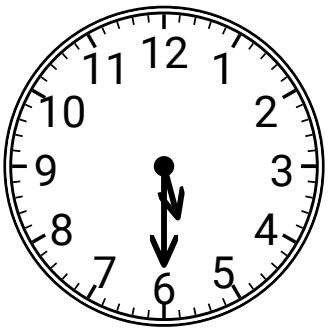

Half past 5:00

3) 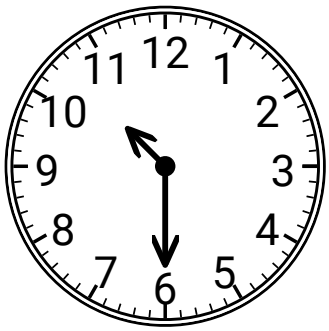

Half past 10:00

4) 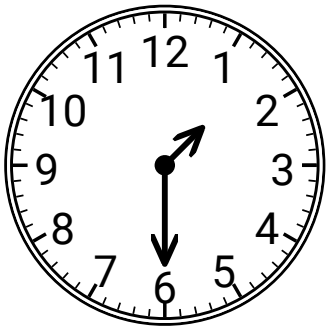

Half past 1:00

5) 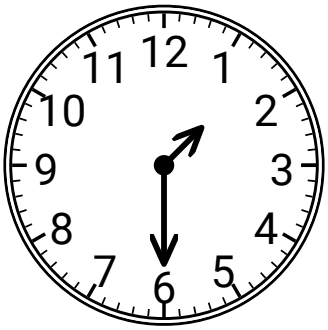

Half past 1:00

6) 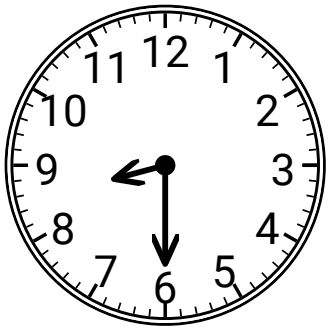

Half past 8:00

7) 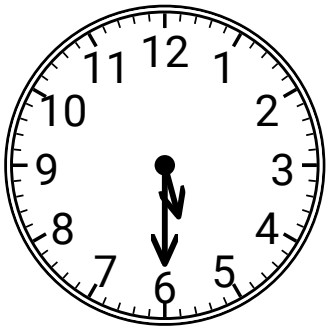

Half past 5:00

8) 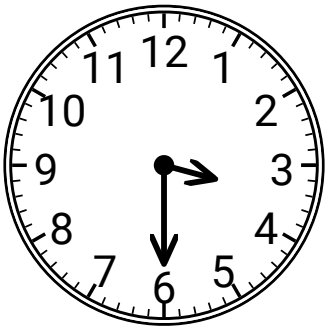

Half past 3:00

9) 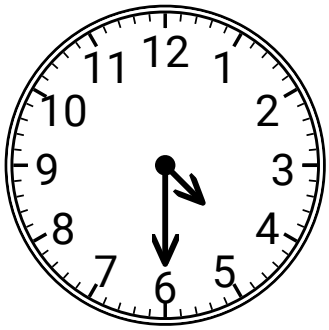

Half past 4:00

TEMPLATETROVE.COM