Telling Time Worksheet #1-3

Solutions

1)

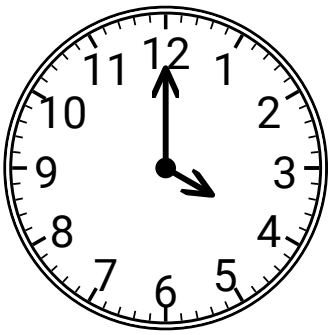

4 o'clock

2)

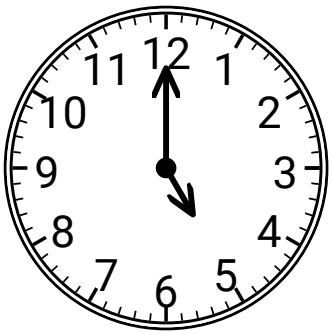

5 o'clock

3)

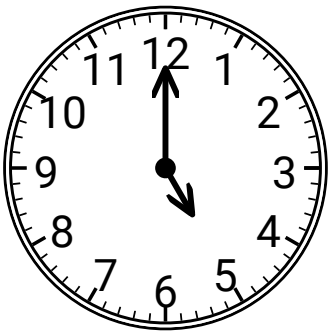

5 o'clock

4)

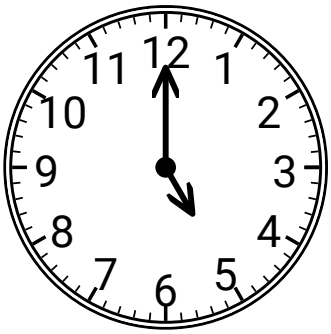

5 o'clock

5)

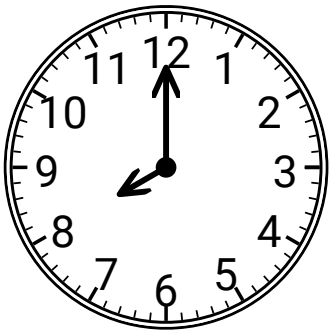

8 o'clock

6)

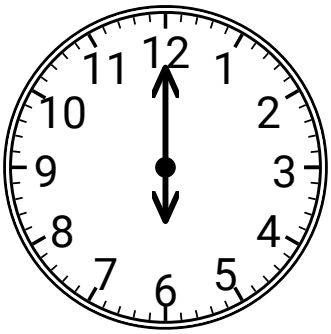

6 o'clock

7)

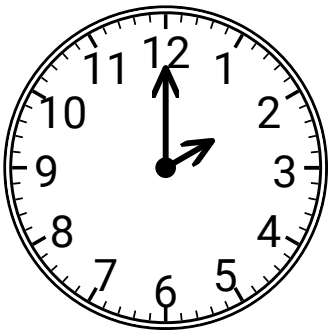

2 o'clock

8)

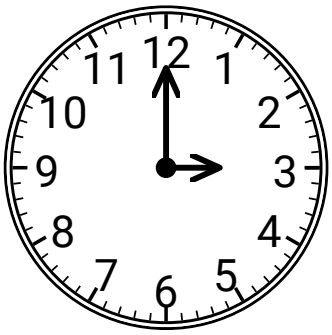

3 o'clock

9)

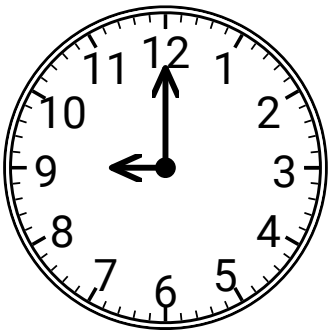

9 o'clock

TEMPLATETROVE.COM