Telling Time Worksheet #1-2

Write the time shown below each clock.

1)

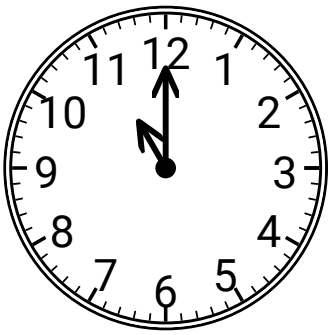

___ o'clock

2)

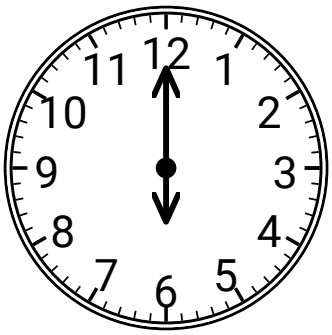

___ o'clock

3)

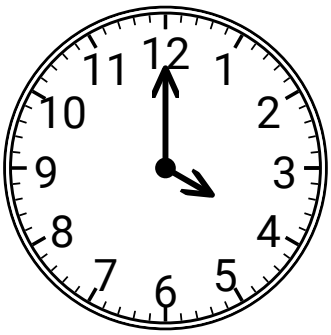

___ o'clock

4)

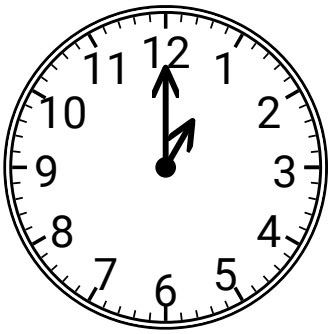

___ o'clock

5)

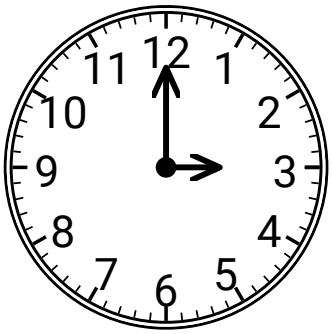

___ o'clock

6)

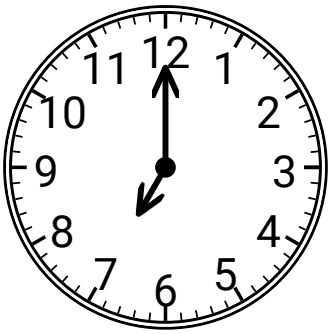

___ o'clock

7)

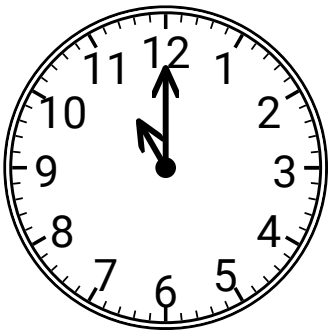

___ o'clock

8)

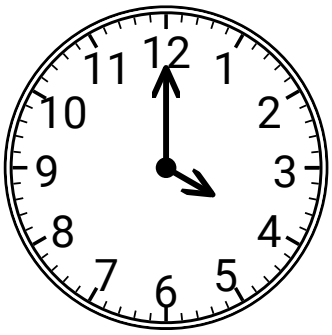

___ o'clock

9)

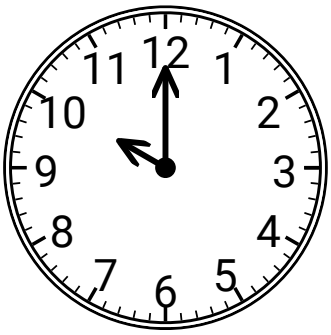

___ o'clock

TEMPLATETROVE.COM